Number Stories

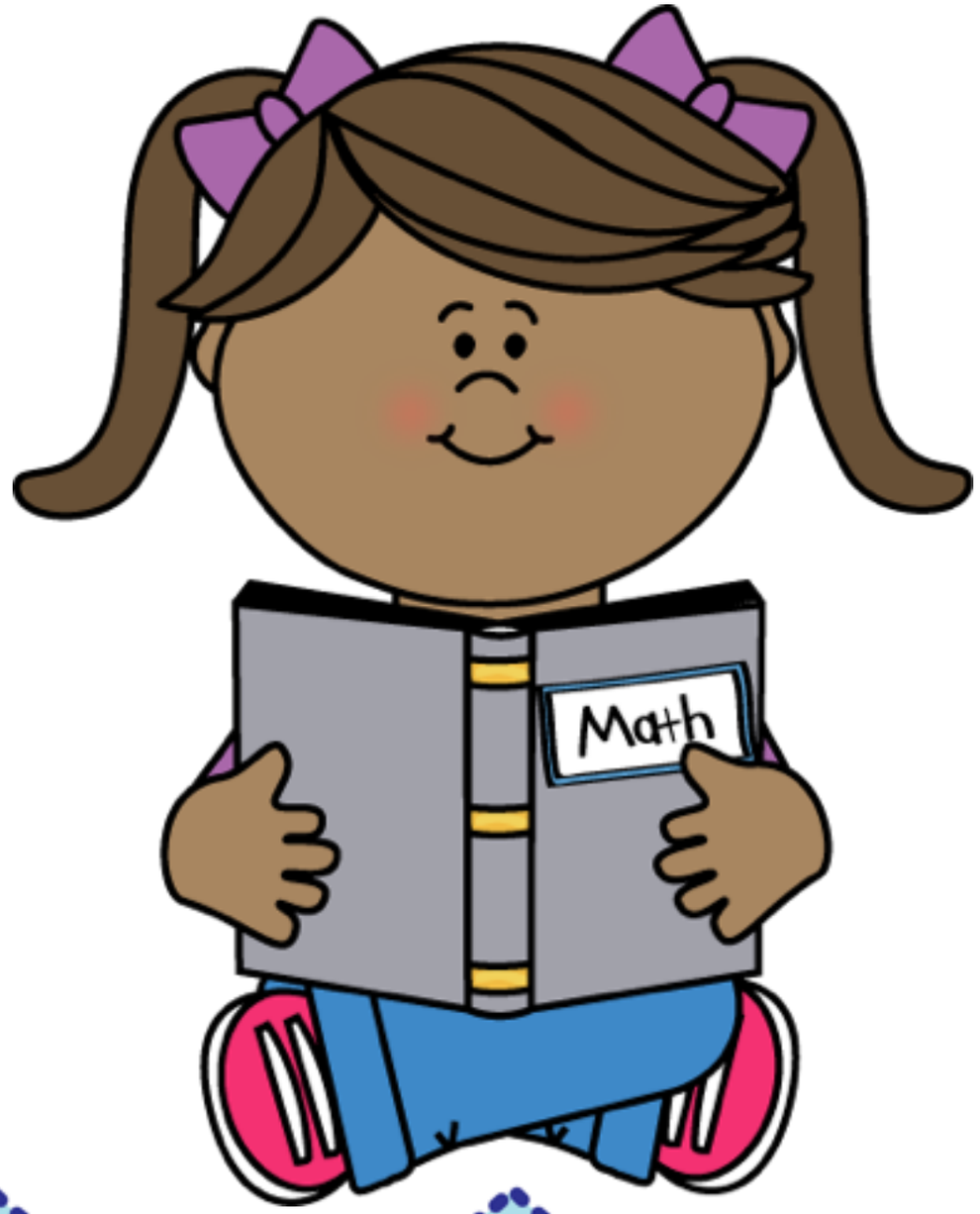

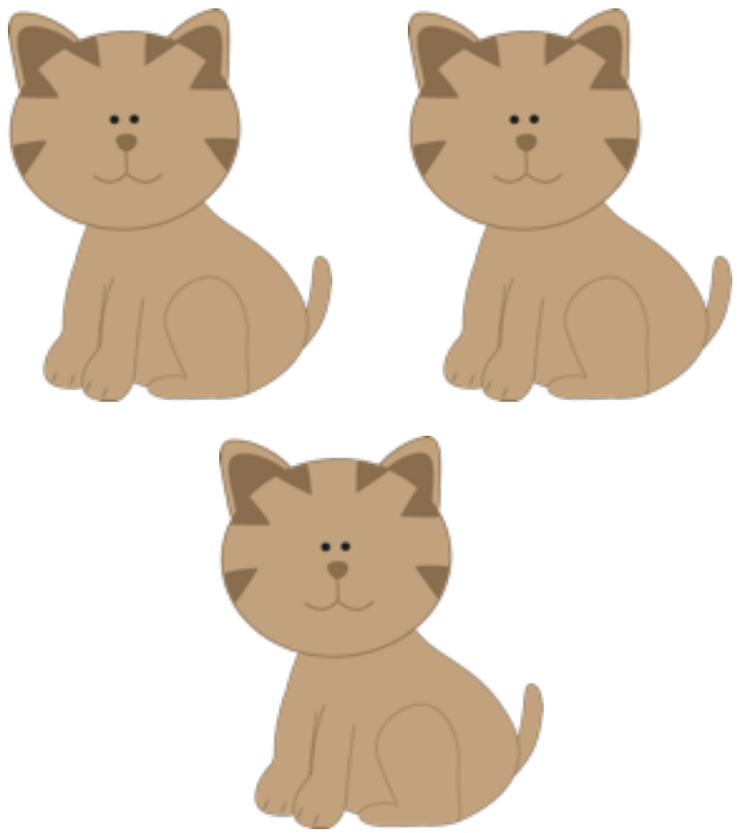

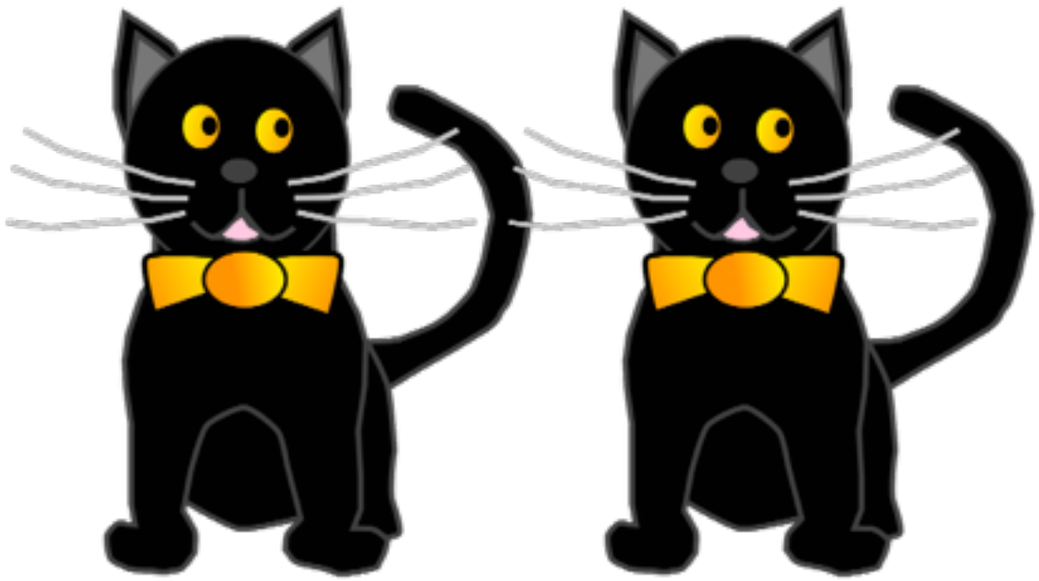

Sarah has 3 brown cats and 2 black cats.
How many cats does Sarah have?

_____ ○ _____ ○ _____

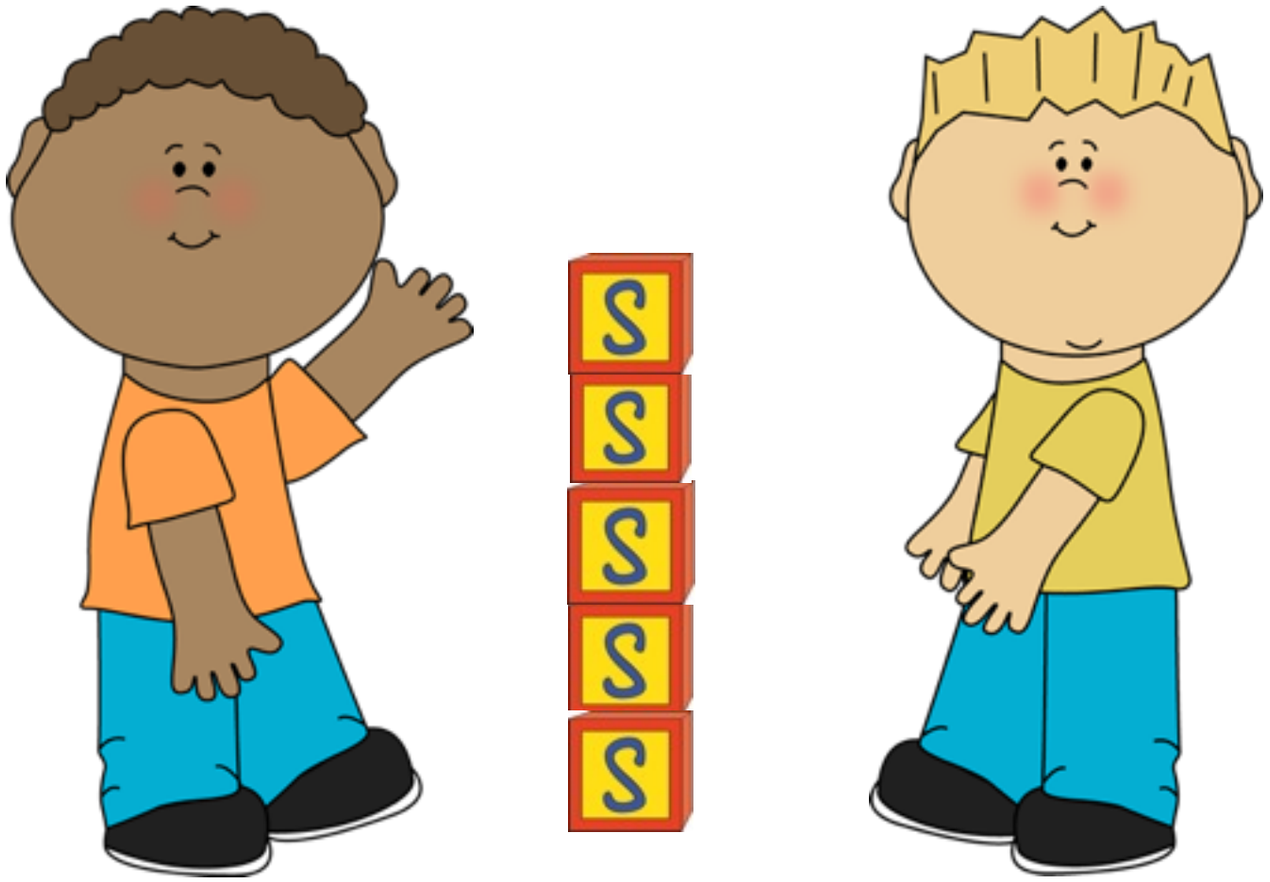

Marcos and Sam made a block tower that was 5 blocks high. The top block fell off. How many blocks high is the tower now?

_____ ○ _____ ○ _____

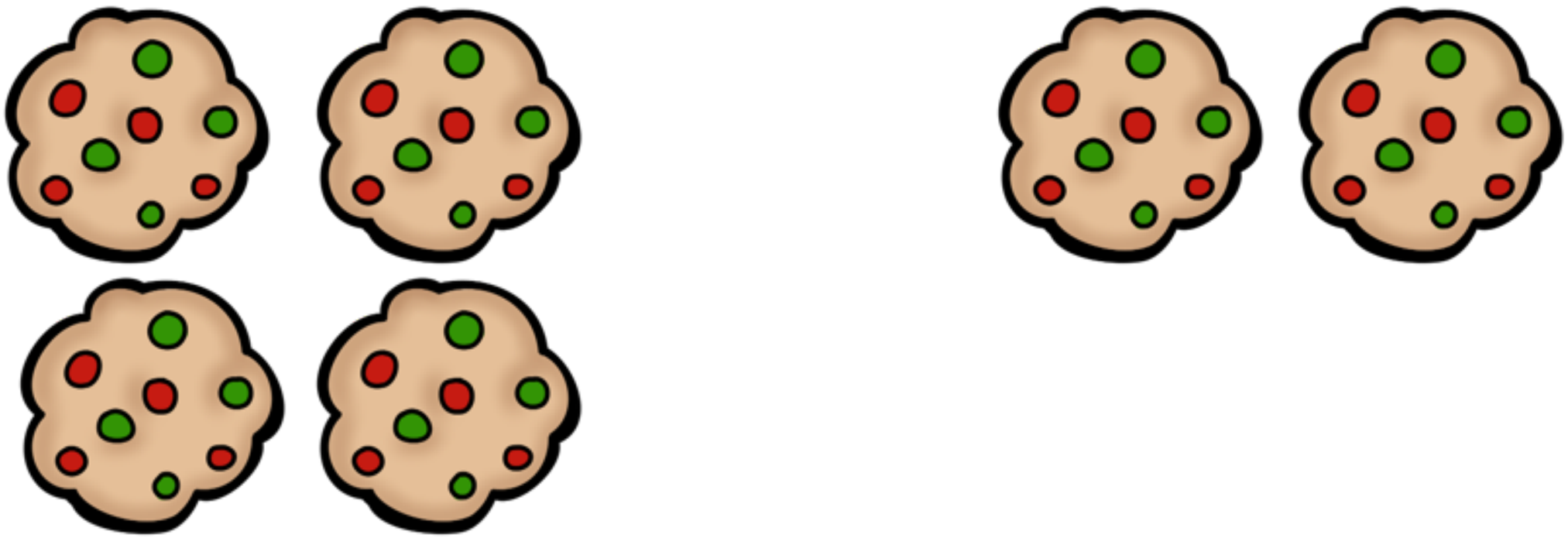

Molly ate 4 cookies and Ben ate 2.
How many cookies did they eat
all together?

_____ ○ _____ ○ _____

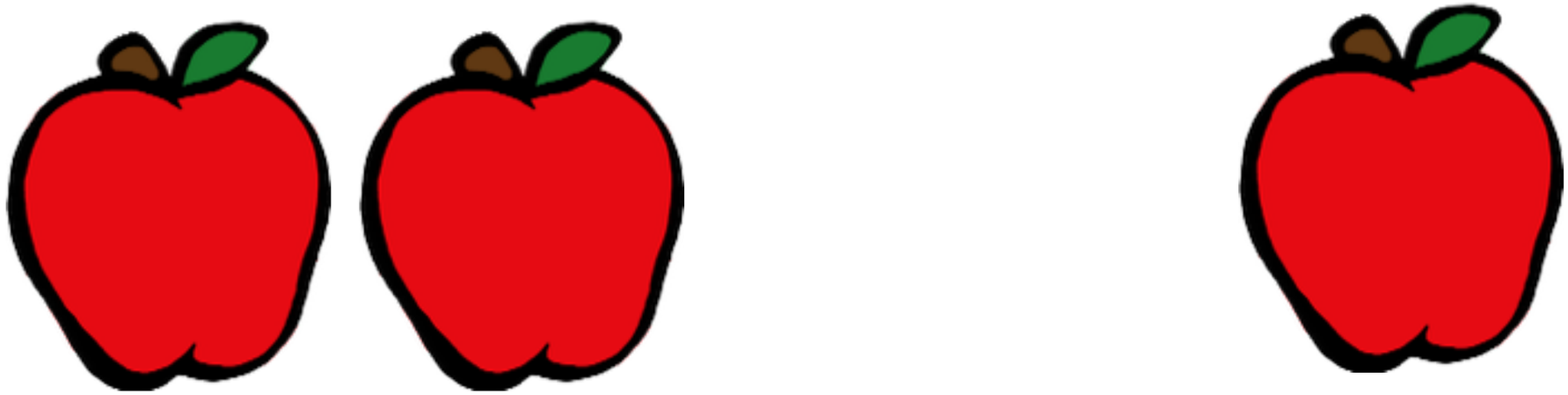

Danny was the snack helper today. He carried 2 apples to the table. Then he got 1 more apple. How many does he have now?

_____ ○ _____ ○ _____

More Number Stories

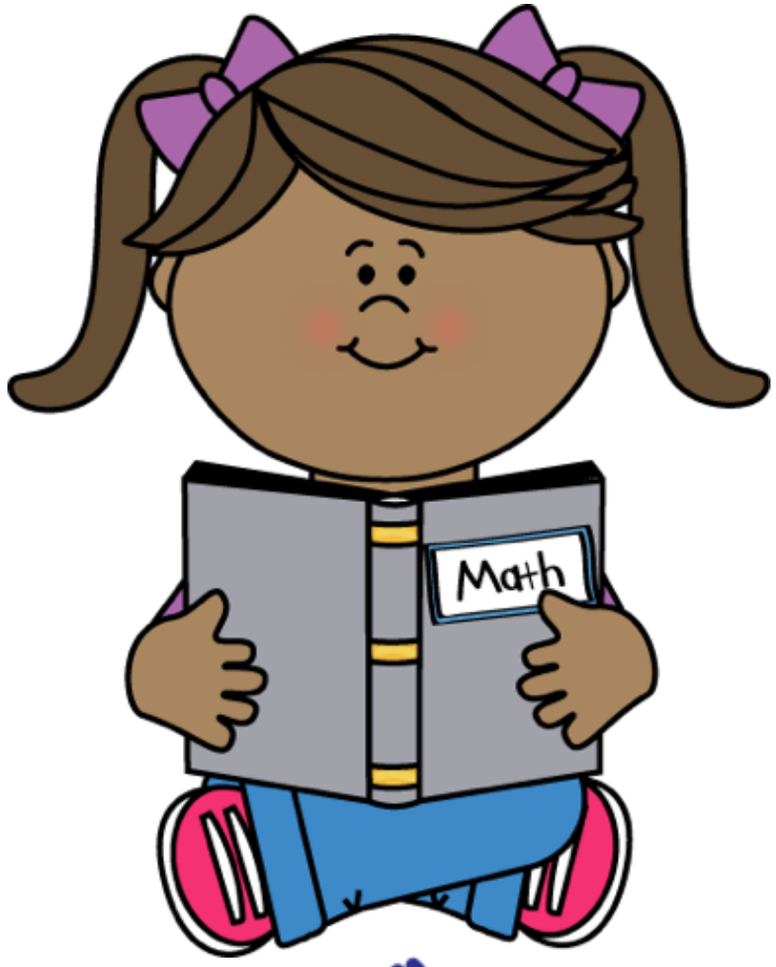

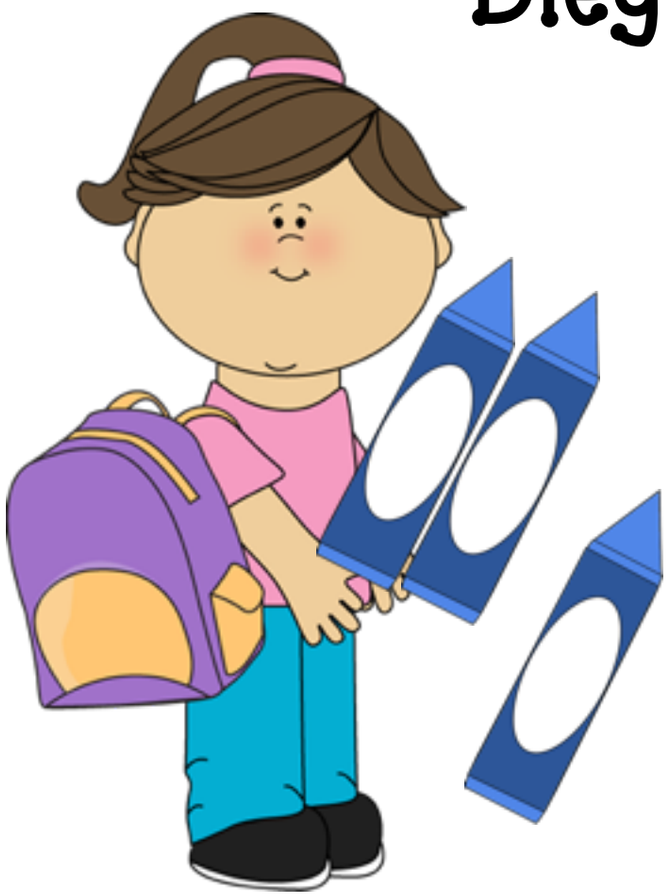

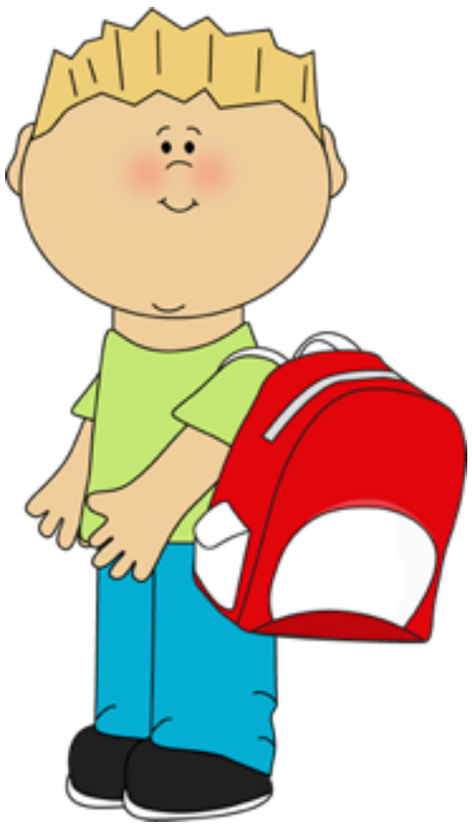

Maya had 2 crayons. Diego gave her some more. Then she had 3 crayons. How many crayons did Diego give her?

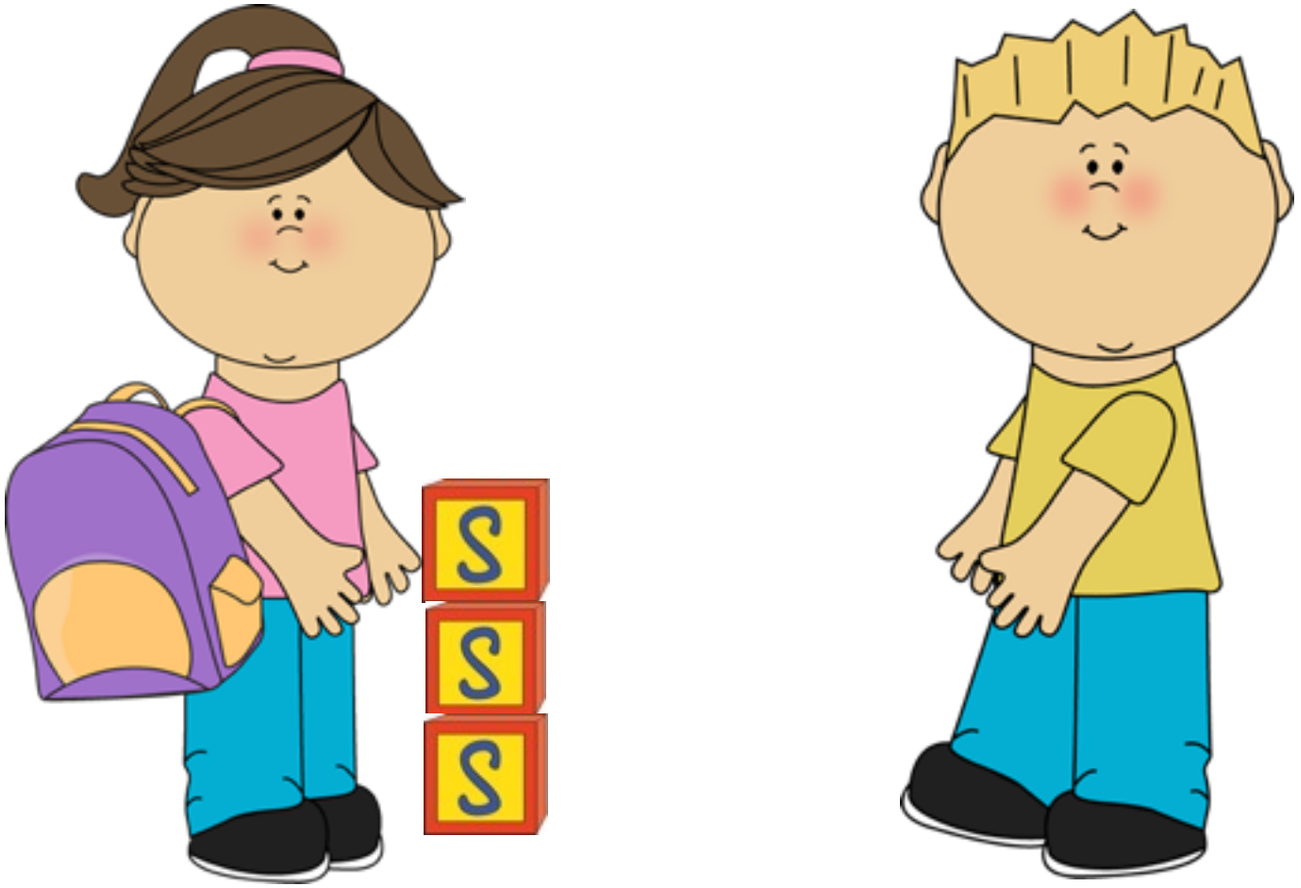

Maya had 3 blocks. She gave some to Eli. Then she had 2 blocks. How many did Maya give to Eli?

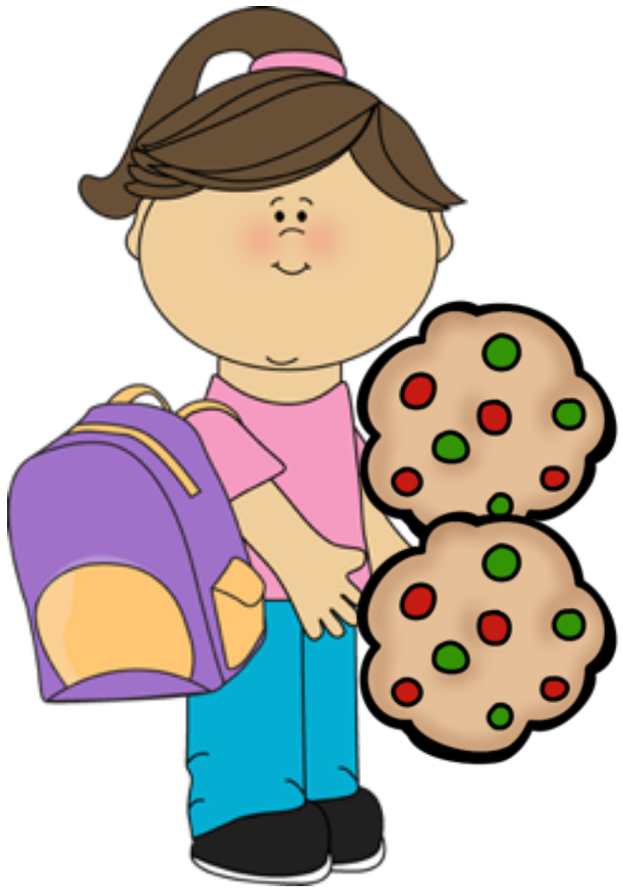

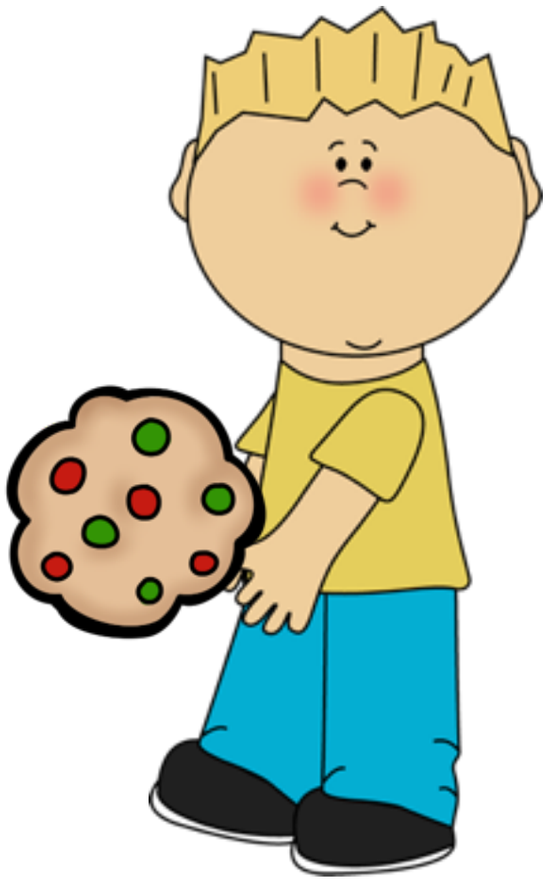

Maya had some cookies. She gave 1 of them to Eli and had 2 left. How many cookies did Maya have to start?

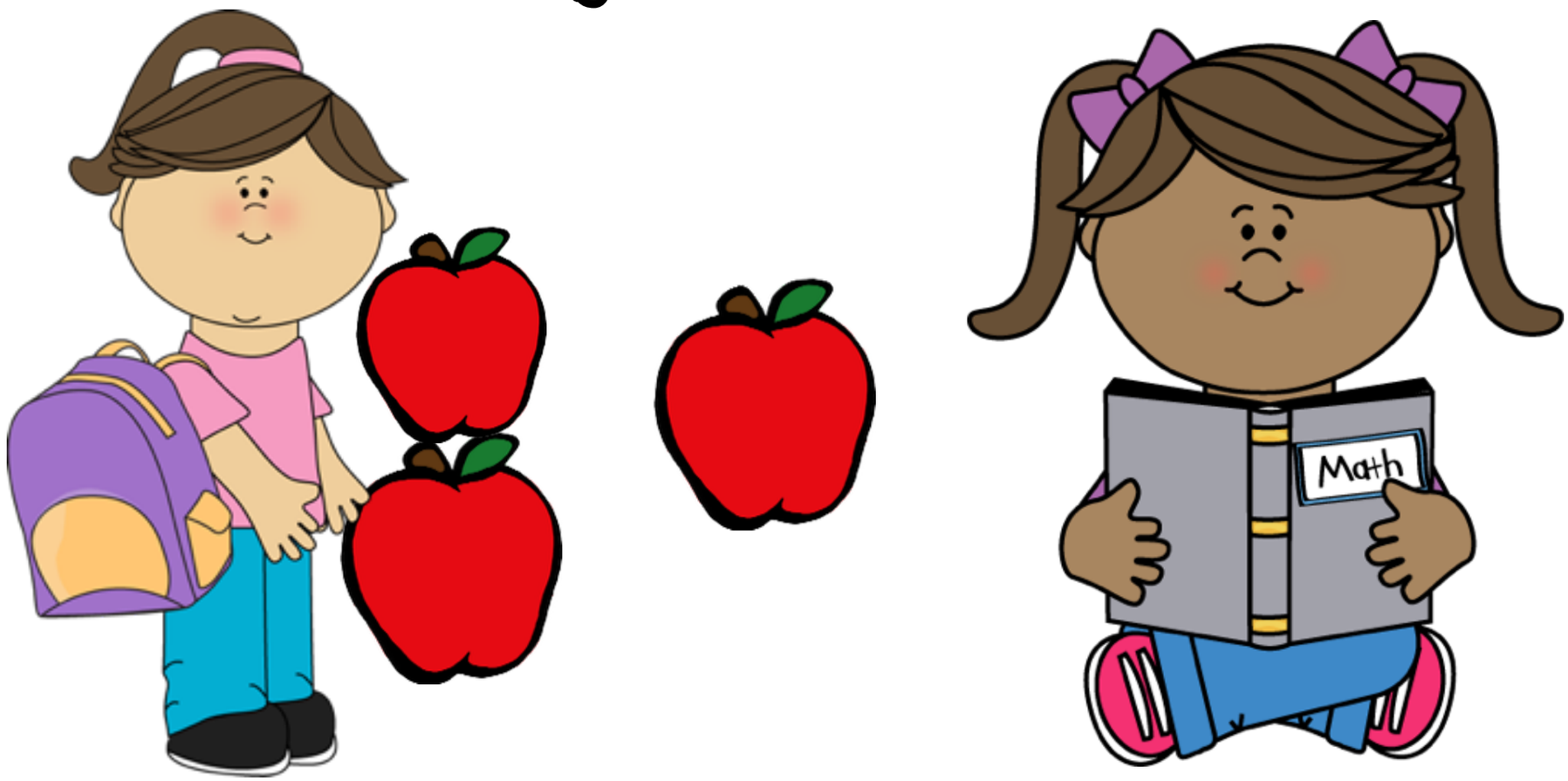

Maya had some apples. She got 1 from Lisa. Then she had 3 apples. How many did Maya have to start?