Ten Bears on a Bus

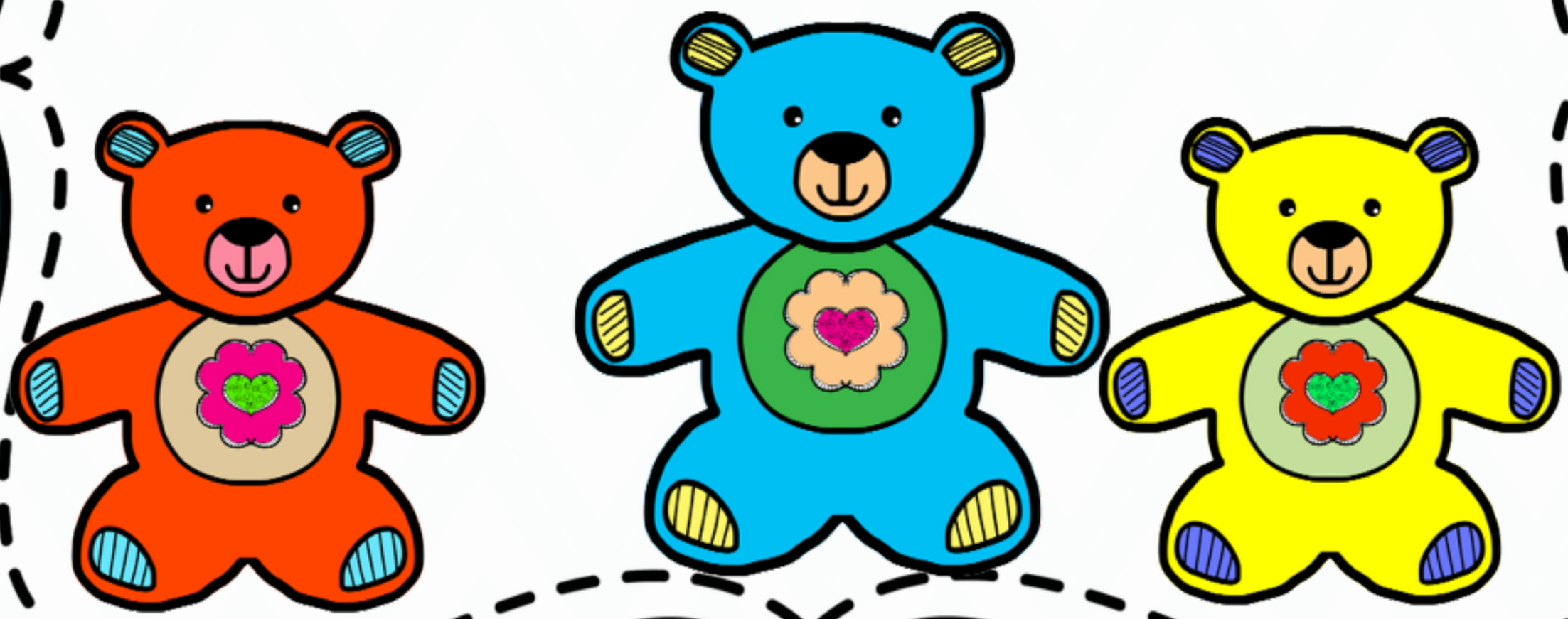

Put this many red bears on the ten frame.

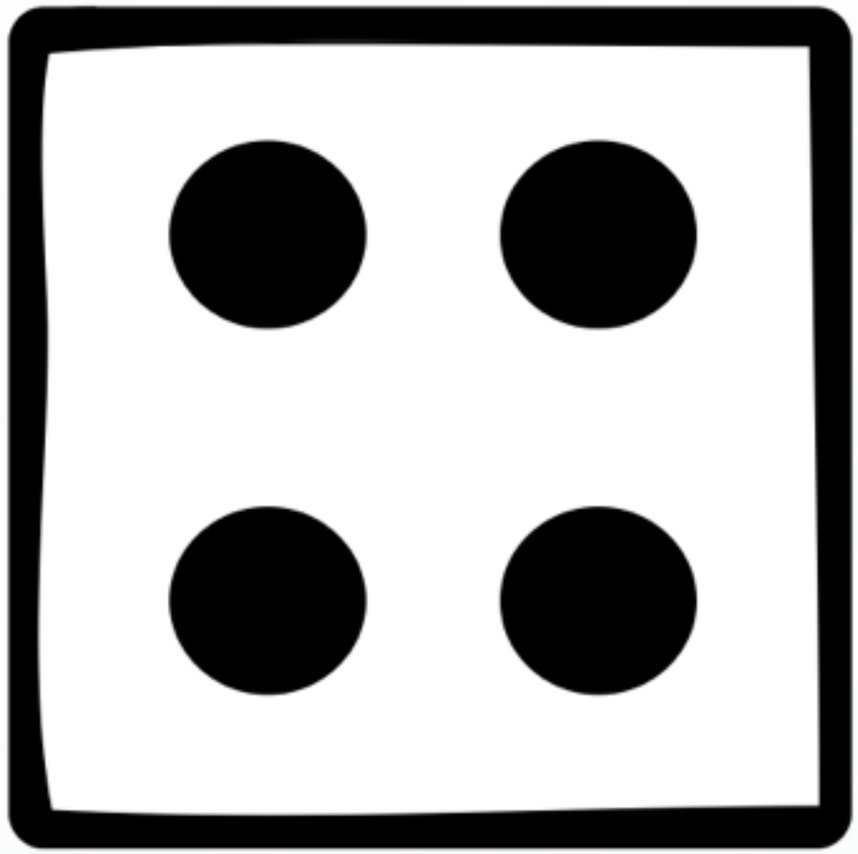

Fill in the remaining squares with blue bears.

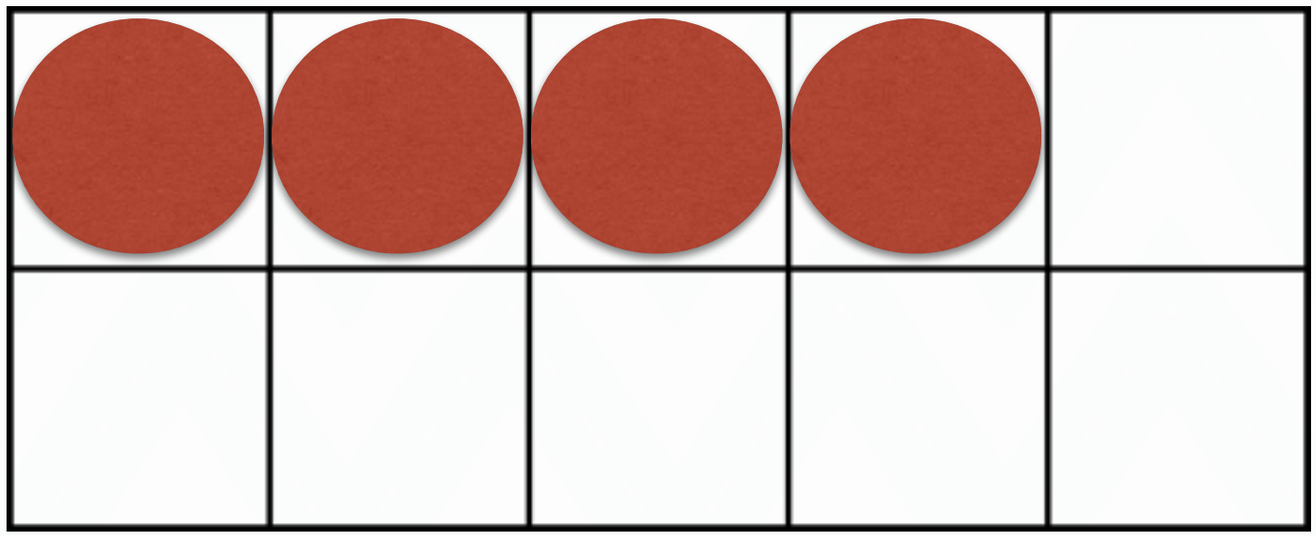

Now write a number sentence

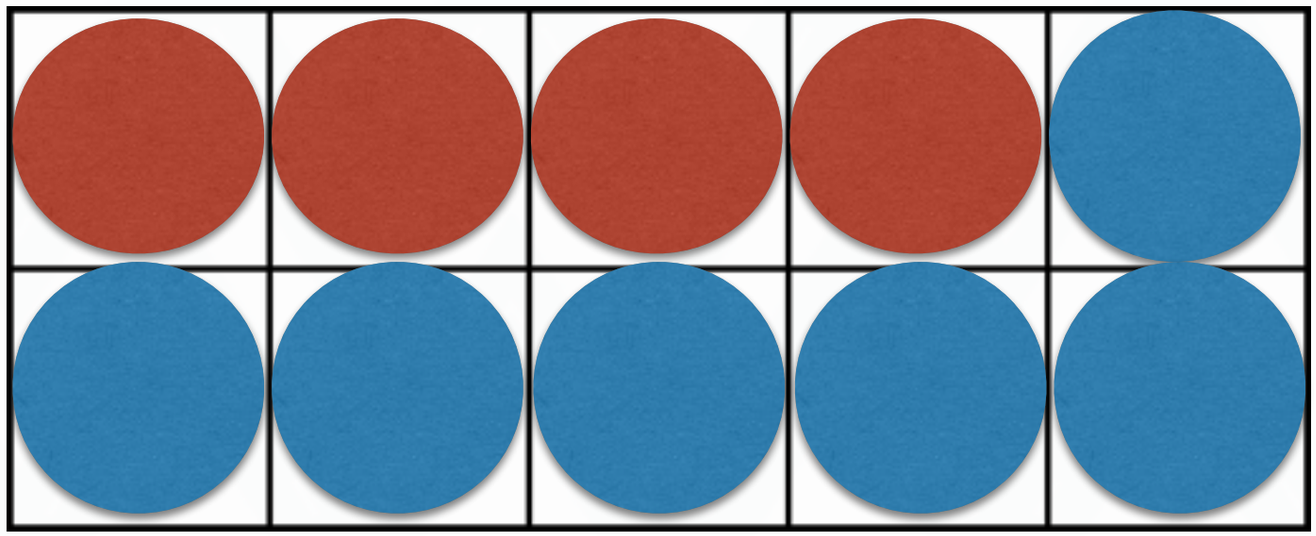

_____ + _____ = _____

Put this many red bears on the ten frame.

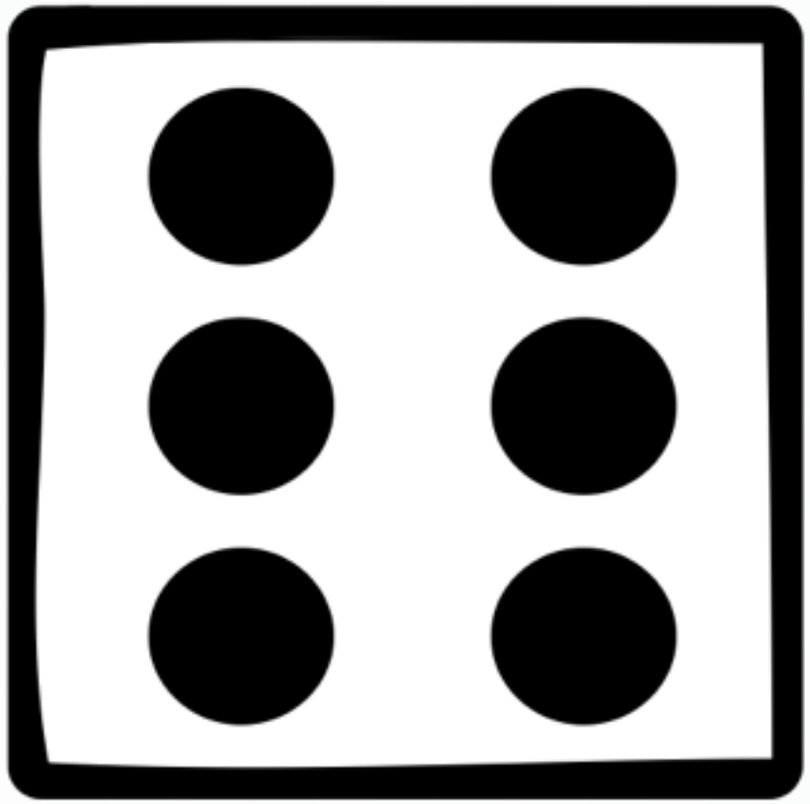

Fill in the remaining squares with blue bears.

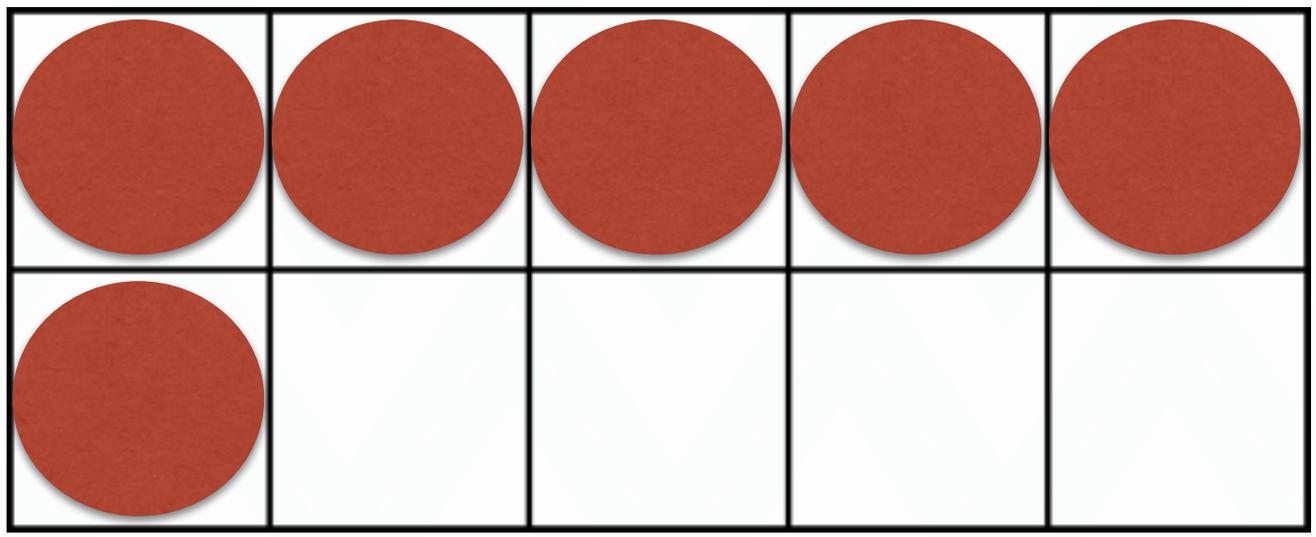

Now write a number sentence

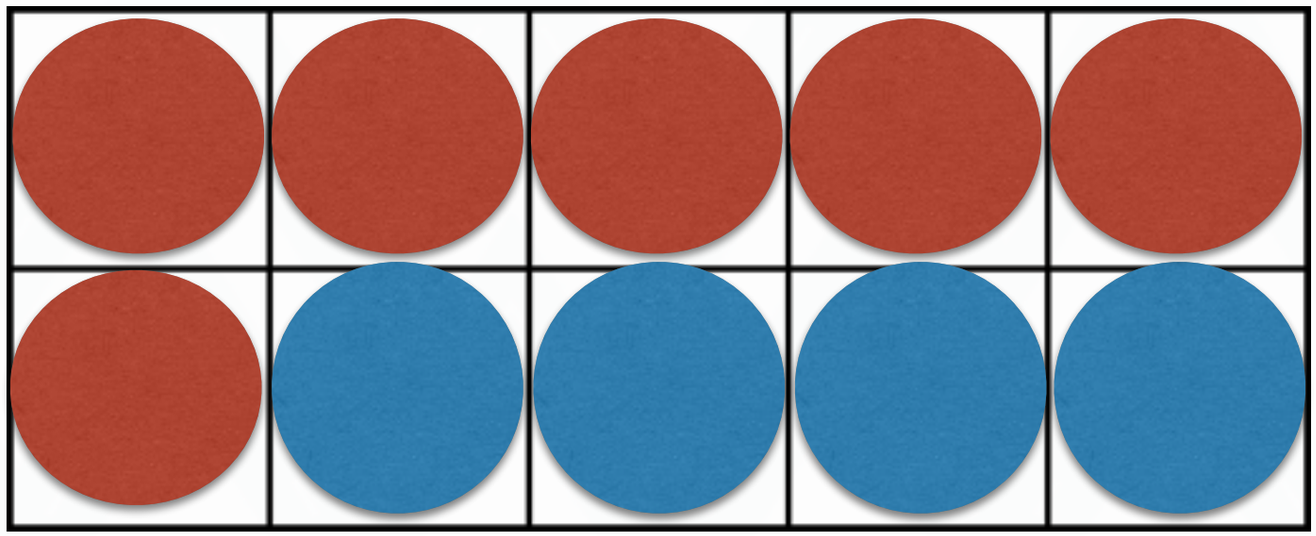

_____ + _____ = _____

Put this many red bears on the ten frame.

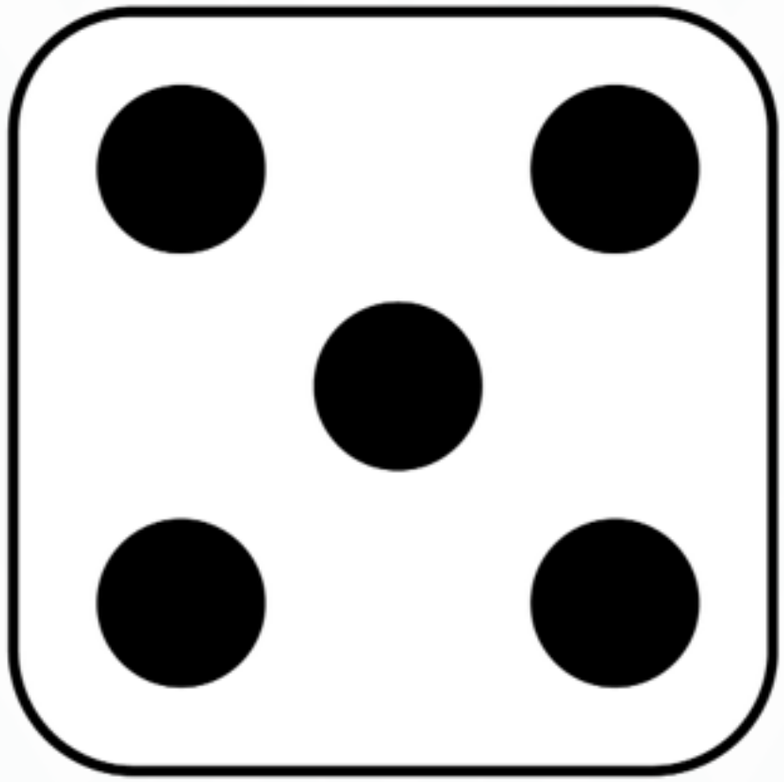

Fill in the remaining squares with blue bears.

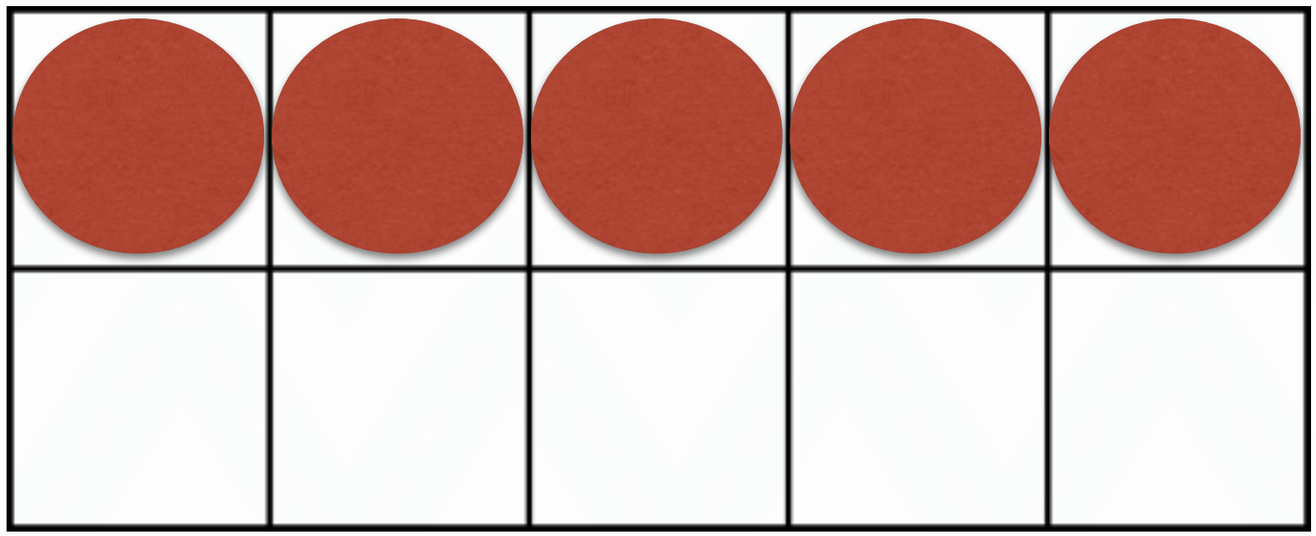

Now write a number sentence

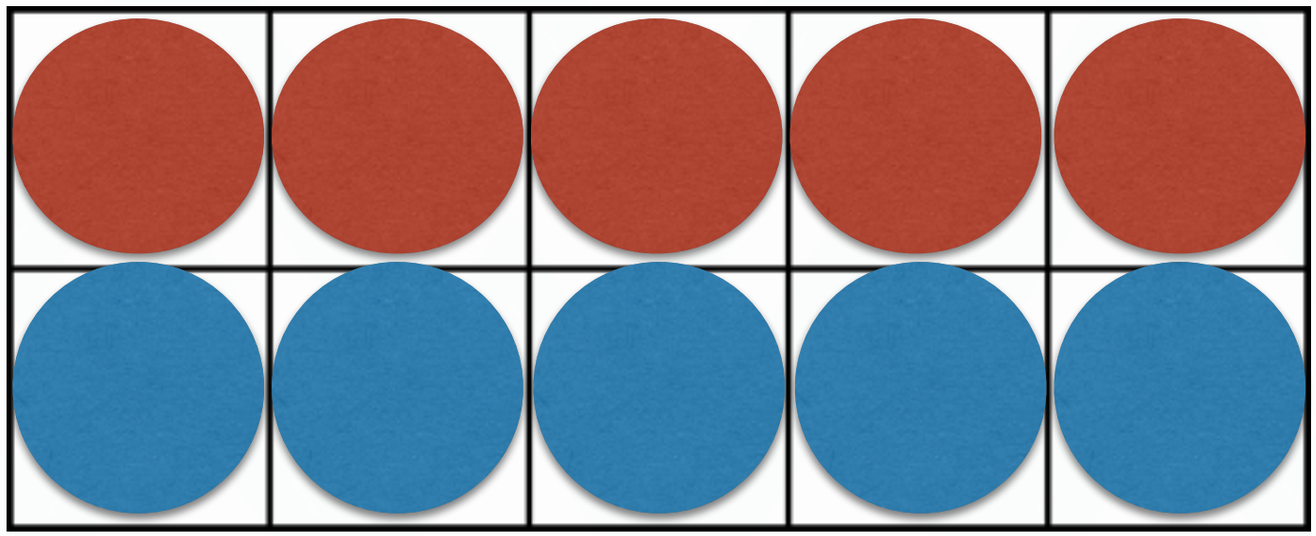

_____ + _____ = _____

Put this many red bears on the ten frame.

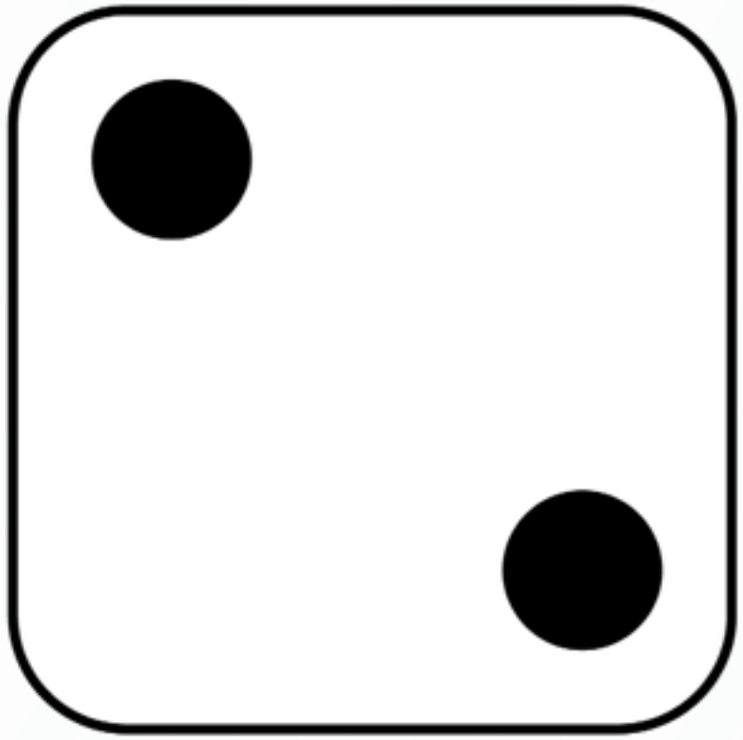

Fill in the remaining squares with blue bears.

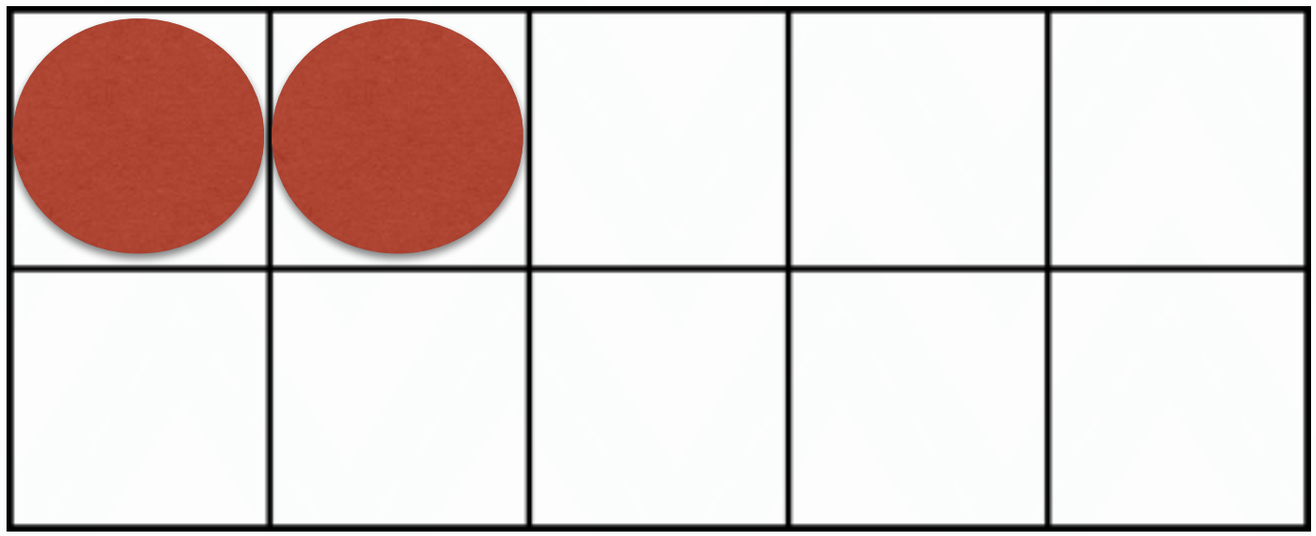

Now write a number sentence

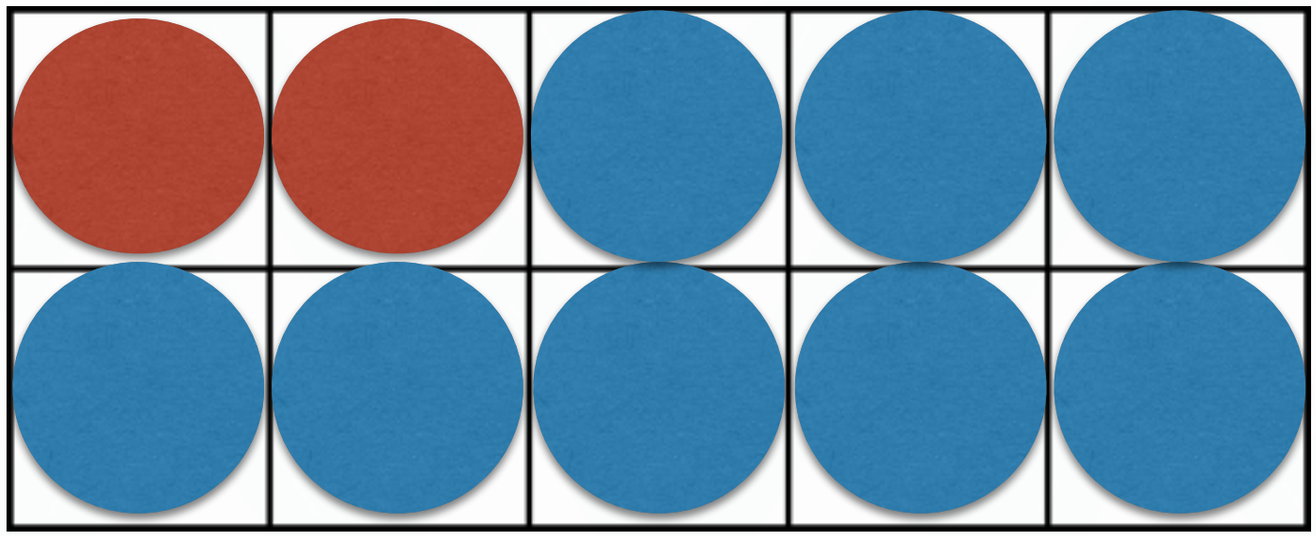

_____ + _____ = _____